Giggle Academy

Scan the QR code to download the Giggle APP and get a lifetime English learning membership!

Order the heights of 3 objects

Grade 1 Measurement Worksheet

In each row, write "shortest" under the shortest item and "tallest" under the tallest item.

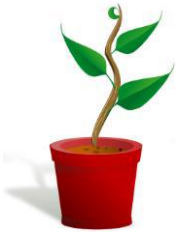	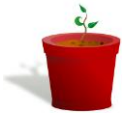	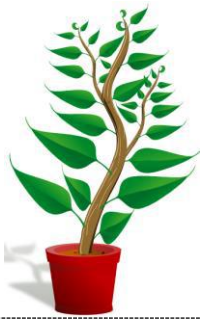
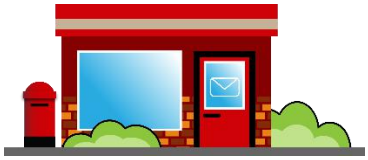	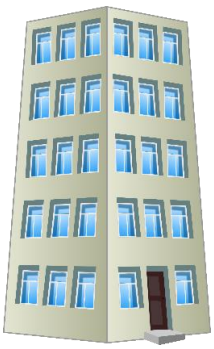	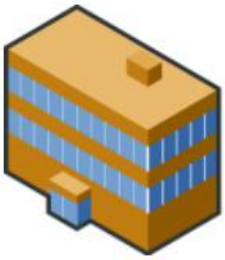
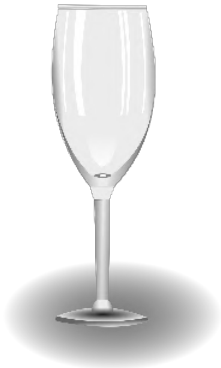	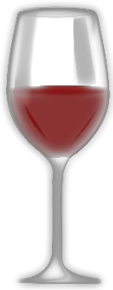	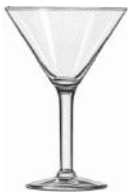

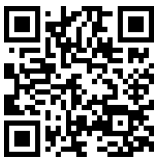

Answers

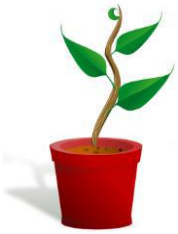	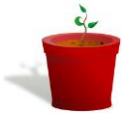	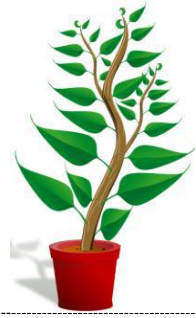
	shortest	tallest
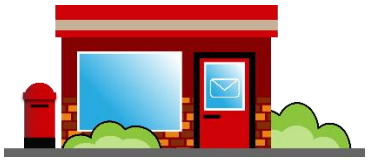	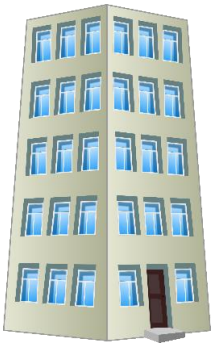	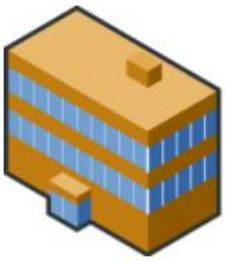
shortest	tallest	
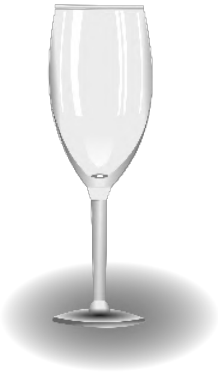	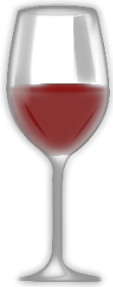	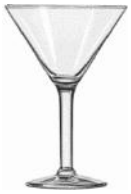
tallest		shortest