Giggle Academy

Scan the QR code to download the Giggle APP and get a lifetime English learning membership!

Counting objects (numbers 1-20)

Grade 1 Numbers & Counting Worksheet

Circle the correct number of objects.

Circle 9 drops.

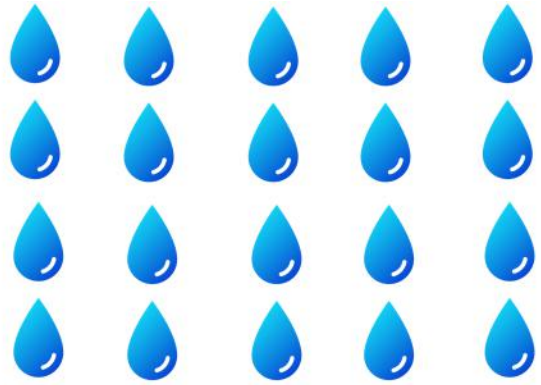

Circle 12 stars.

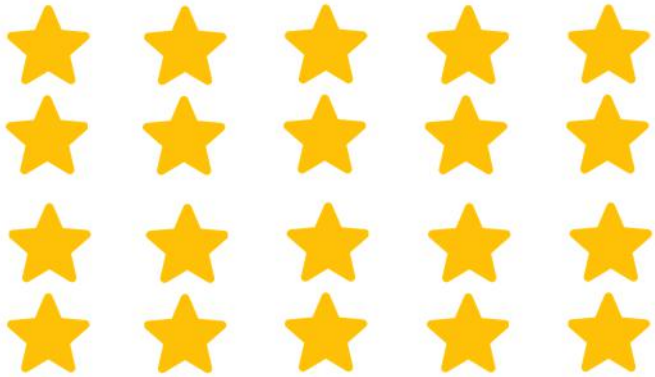

Circle 15 pencils.

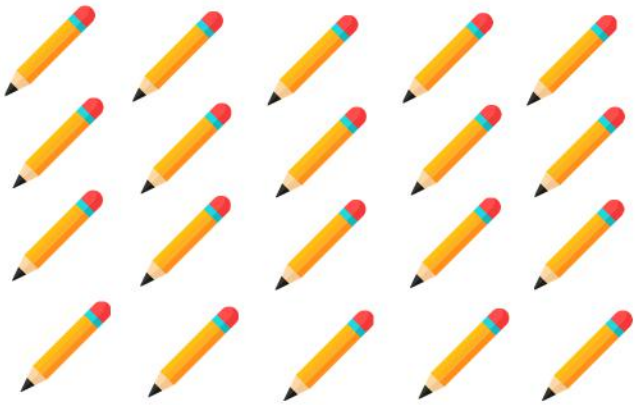

Circle 18 hearts.

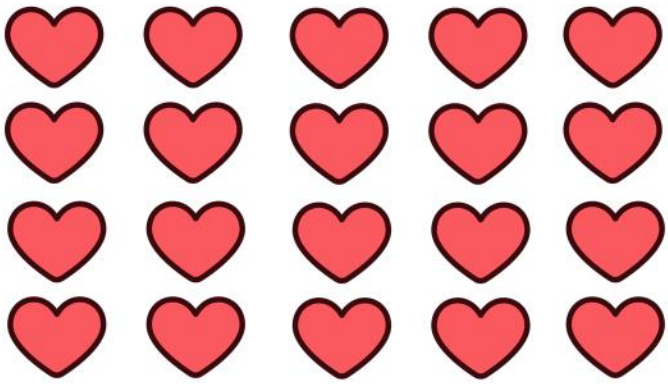

Circle 11 notes.

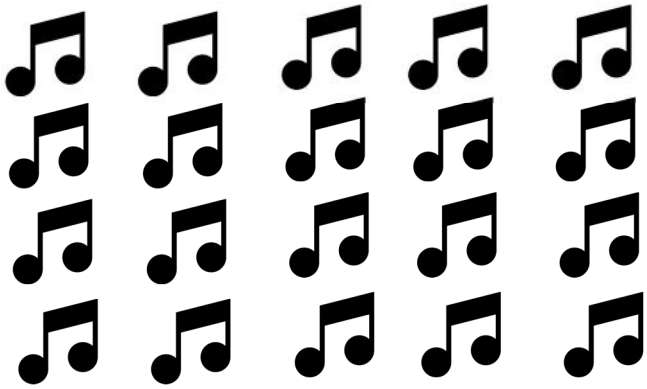

Circle 19 balls.

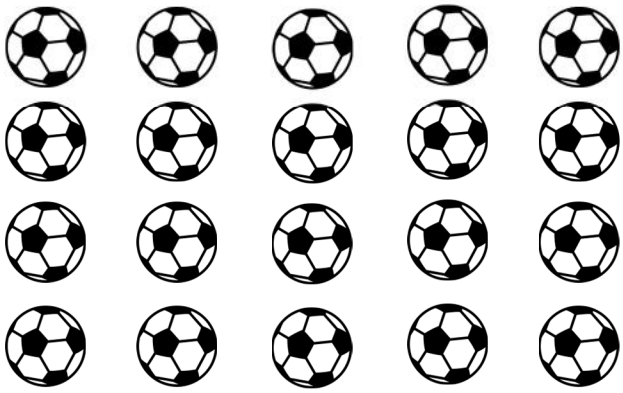