Giggle Academy

Scan the QR code to download the Giggle APP and get a lifetime English learning membership!

Order the lengths of 3 objects

Grade 1 Measurement Worksheet

In each row, write "shortest" under the shortest item and "longest" under the longest item.

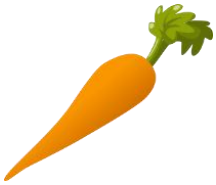	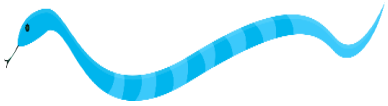	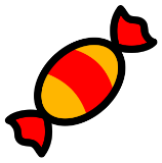
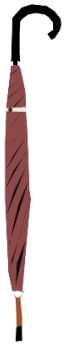	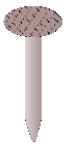	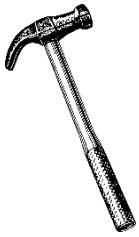
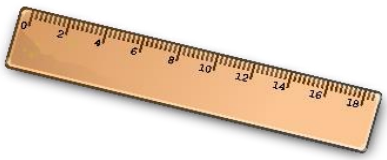	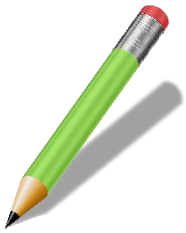	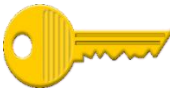

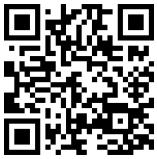

Answers

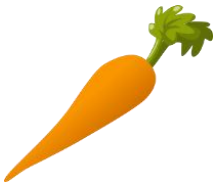	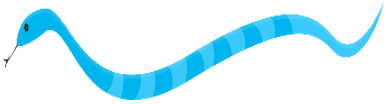	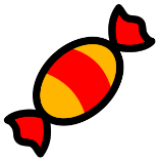
	longest	shortest
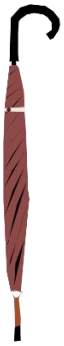	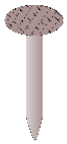	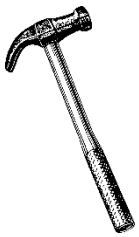
longest	shortest	
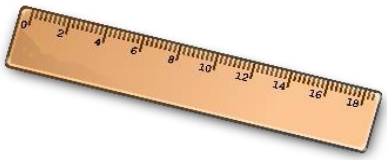	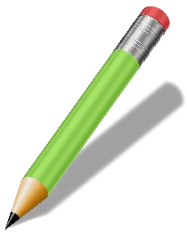	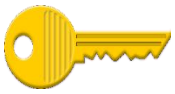
longest		shortest